Name: _____ Date _____

Topic: Transformations - Worksheet 1

Label each figure with the correct term.

Translation (slide) **Rotation** (turn) **Reflection** (flip)

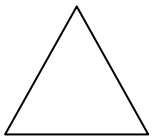	1.	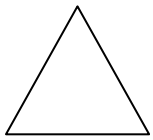	2.	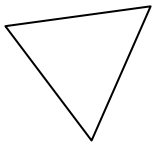
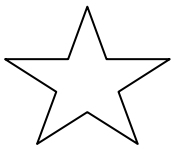	3.	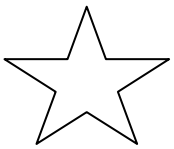	4.	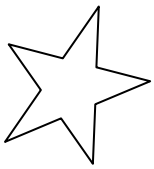
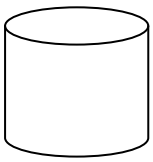	5.	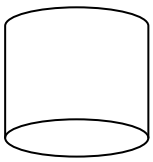	6.	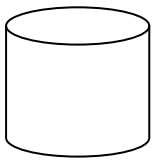
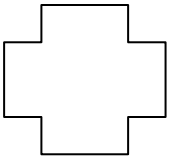	7.	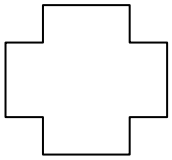	8.	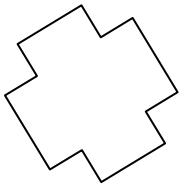
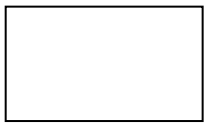	9.	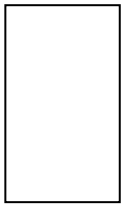	10.	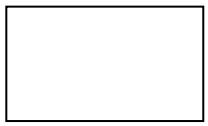

Tons of Free Math Worksheets at: © www.mathworksheetsland.com

Name: _____ Date _____

Topic: Transformations - Worksheet 2

Label each figure with the correct term.

Translation (slide) **Rotation** (turn) **Reflection** (flip)

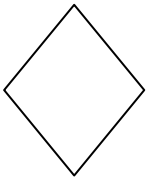	1.	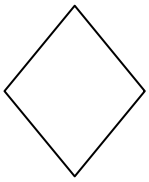	2.	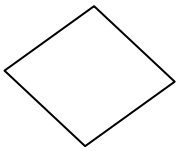
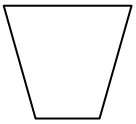	3.	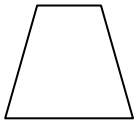	4.	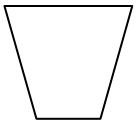
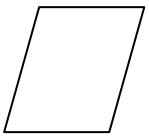	5.	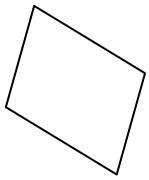	6.	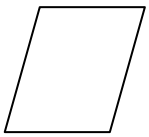
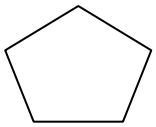	7.	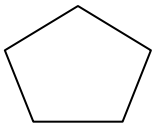	8.	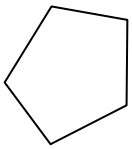
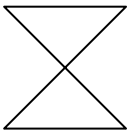	9.	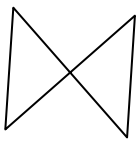	10.	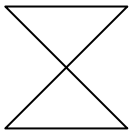

Tons of Free Math Worksheets at: © www.mathworksheetsland.com

Name: _____ Date _____

Topic: Transformations - Worksheet 3

Label each figure with the correct term.

Translation (slide) **Rotation** (turn) **Reflection** (flip)

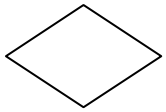	1.	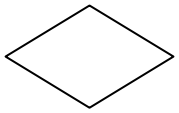	2.	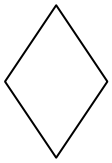
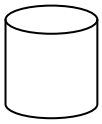	3.	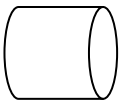	4.	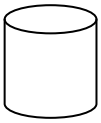
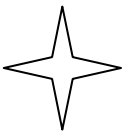	5.	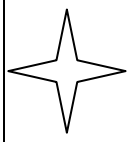	6.	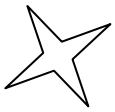
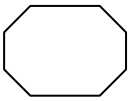	7.	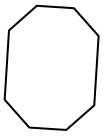	8.	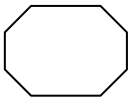
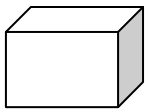	9.	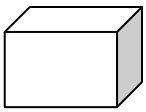	10.	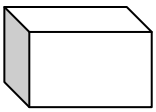

Tons of Free Math Worksheets at: © www.mathworksheetsland.com

Name: _____ Date _____

Topic: Transformations - Worksheet 4

Label each figure with the correct term.

Translation (slide) **Rotation** (turn) **Reflection** (flip)

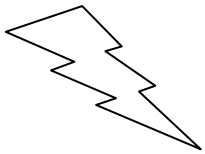	1.	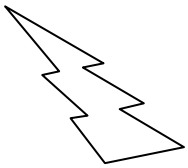	2.	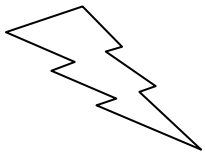
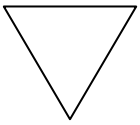	3.	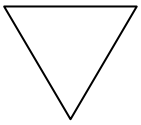	4.	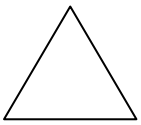
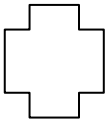	5.	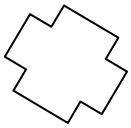	6.	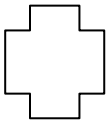
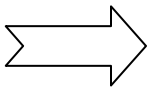	7.	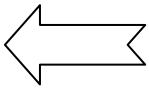	8.	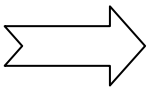
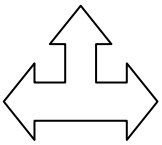	9.	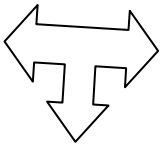	10.	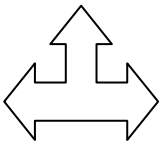

Tons of Free Math Worksheets at: © www.mathworksheetsland.com

Name: _____ Date _____

Topic: Transformations - Worksheet 5

Label each figure with the correct term.

Translation (slide) **Rotation** (turn) **Reflection** (flip)

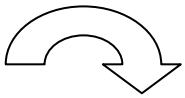	1.	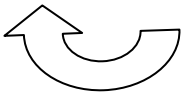	2.	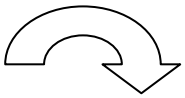
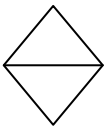	3.	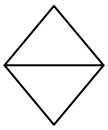	4.	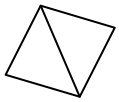
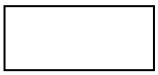	5.	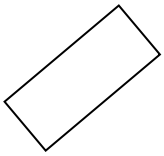	6.	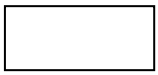
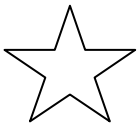	7.	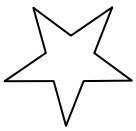	8.	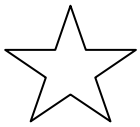
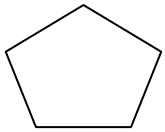	9.	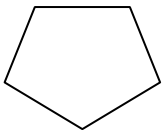	10.	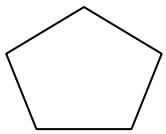

Tons of Free Math Worksheets at: © www.mathworksheetsland.com