Name _____ Date _____

Flying Linear and Nonlinear Graphs

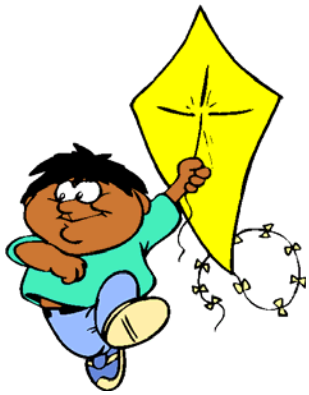

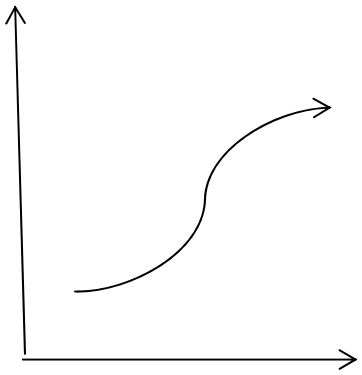

Directions: Identify which graph is linear or nonlinear.

1.

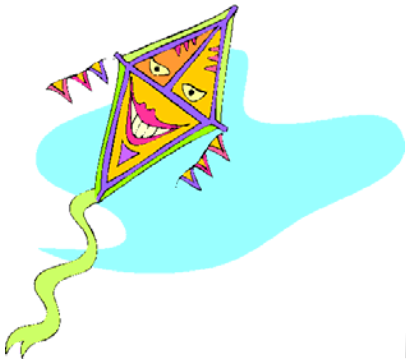

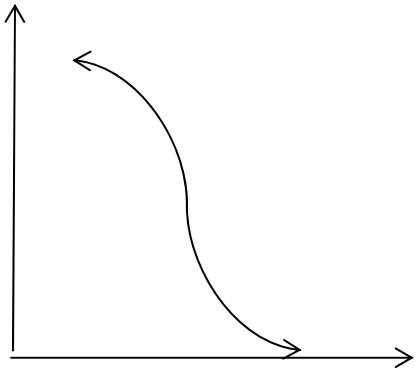

Is this a linear graph? _____

2.

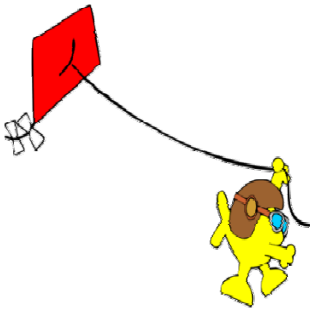

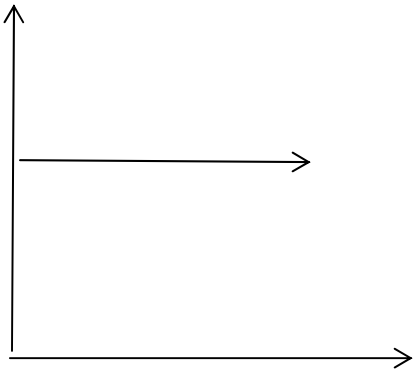

Is this a nonlinear graph? _____

3.

Is this a nonlinear graph? _____

Tons of Free Math Worksheets at: © www.mathworksheetsland.com

Name _____ Date _____

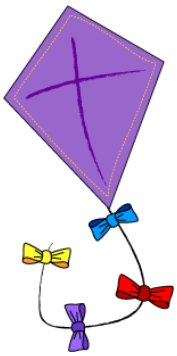

4.

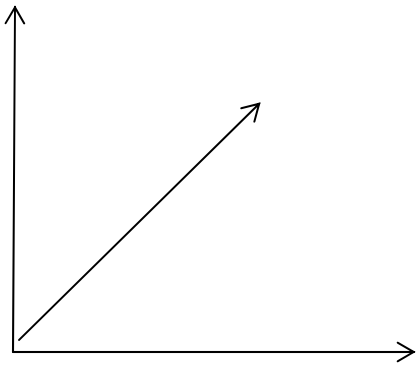

Is this a linear graph? _____

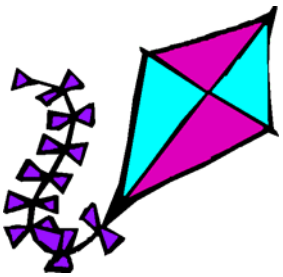

5.

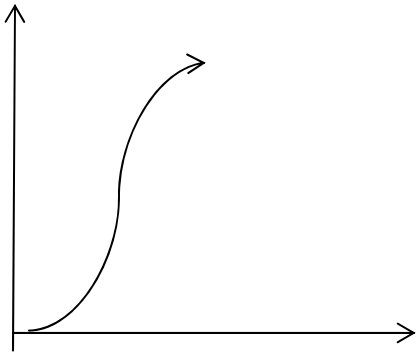

Is this a nonlinear graph? _____

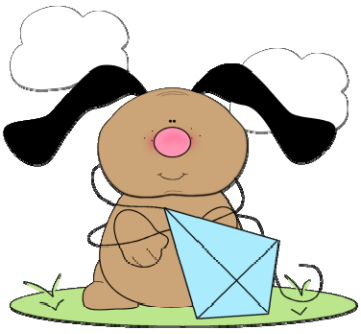

6.

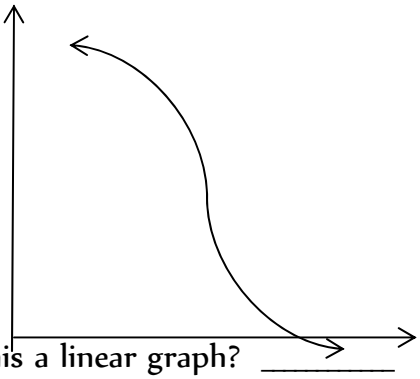

Is this a linear graph? _____

Tons of Free Math Worksheets at: © www.mathworksheetsland.com

Name _____ Date _____

Flying Linear and Nonlinear Graphs

Answer Key

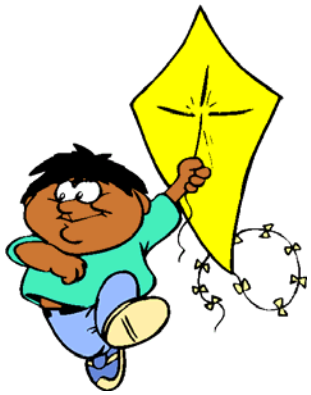

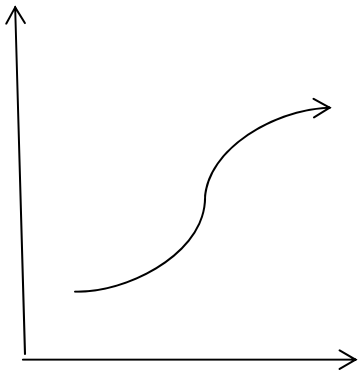

Directions: Identify which graph is linear or nonlinear.

1.

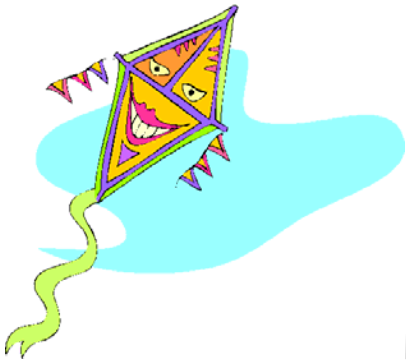

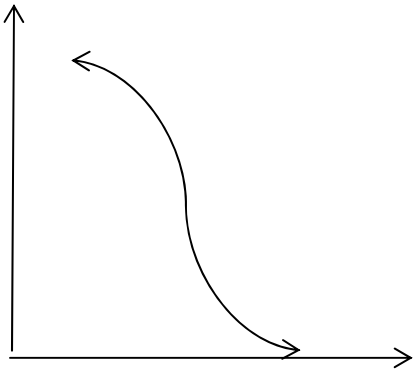

Is this a linear graph? No

2.

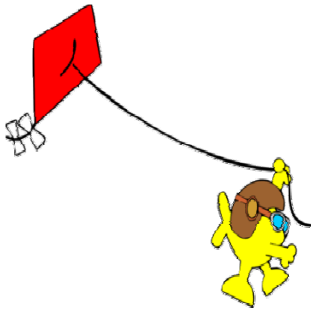

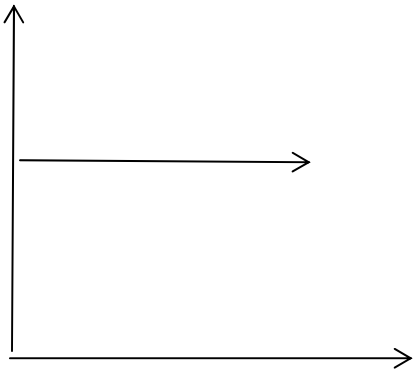

Is this a nonlinear graph? Yes

3.

Is this a nonlinear graph? No

Tons of Free Math Worksheets at: © www.mathworksheetsland.com

Name _____ Date _____

4.

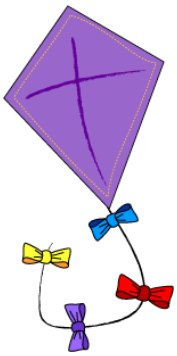

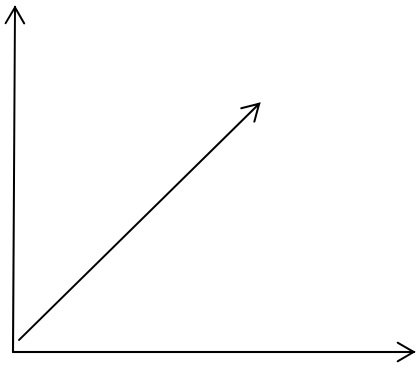

Is this a linear graph? Yes

5.

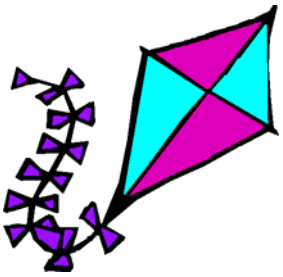

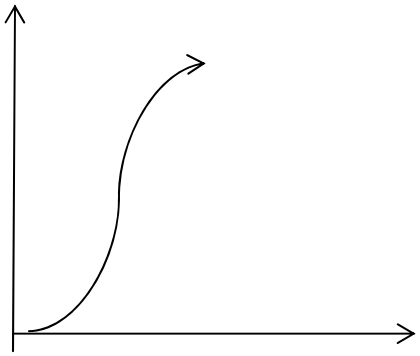

Is this a nonlinear graph? Yes

6.

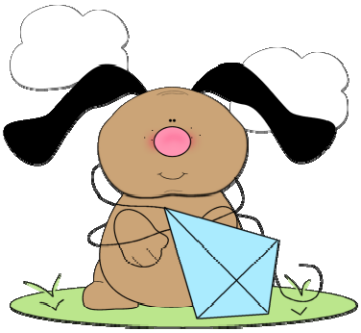

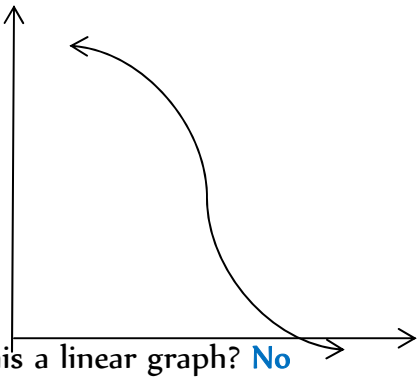

Is this a linear graph? No

Tons of Free Math Worksheets at: © www.mathworksheetsland.com