Name _____ Date _____

Spring Time Length and Height Worksheet

Directions: Answer the following length and height questions.

1. Which of the following flowers is the tallest?

O 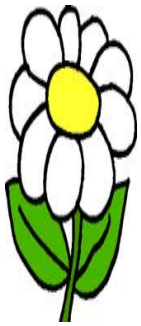 O 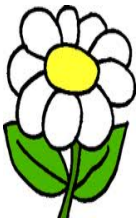 O 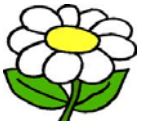

2. Which dragonfly is the longest?

O 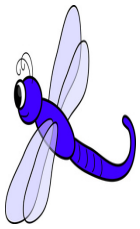 O 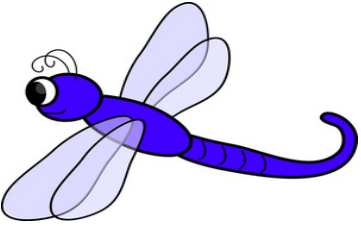 O 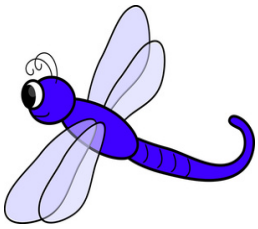

3. Which of the following bees is the shortest?

O 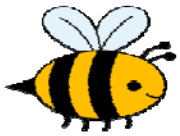 O 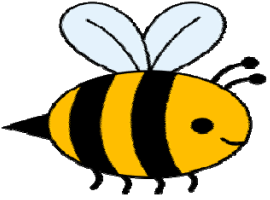 O 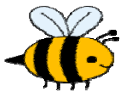

4. Which of the following kites is the shortest?

O 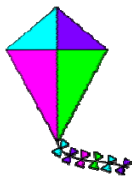 O 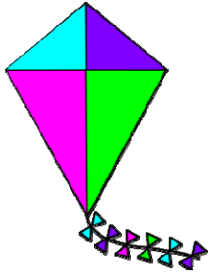 O 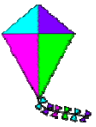

Tons of Free Math Worksheets at: © www.mathworksheetsland.com

Name _____ Date _____

Spring Time Length and Height Worksheet

Answer Key

Directions: Answer the following length and height questions.

1.

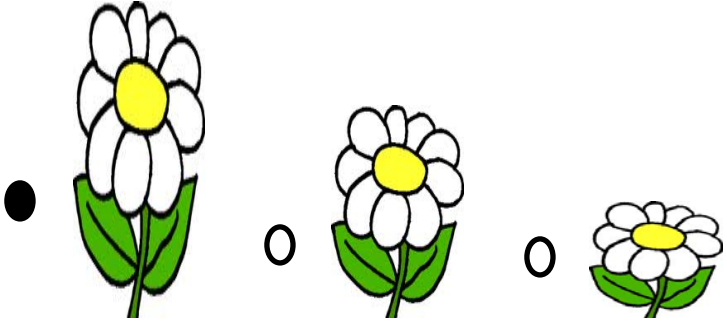

Which of the following flowers is the tallest?

2.

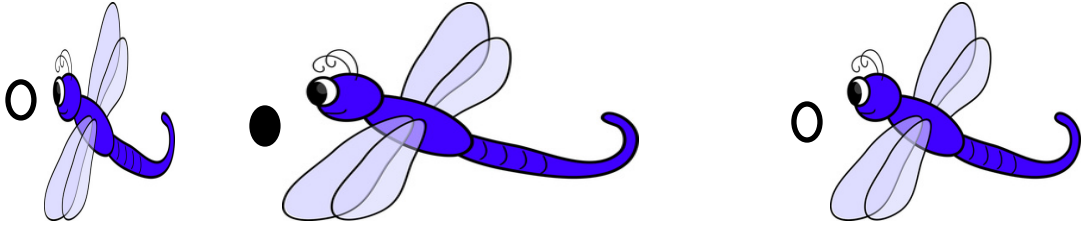

Which dragonfly is the longest?

3.

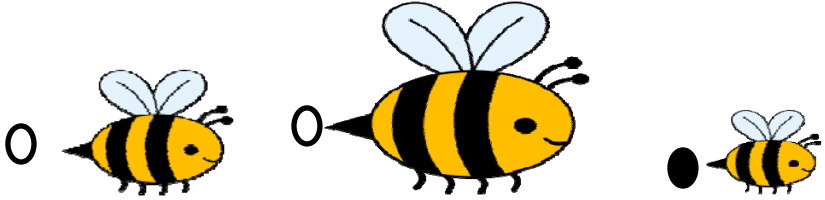

Which of the following bees is the shortest?

4.

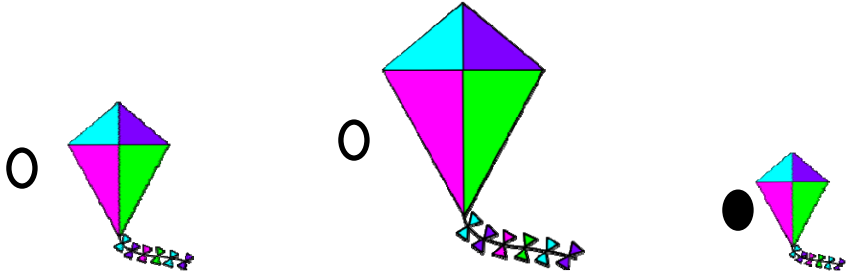

Which of the following kites is the shortest?

Tons of Free Math Worksheets at: © www.mathworksheetsland.com