Name _____ Date _____

Veteran's Day Visual Transportation Differences

Instructions: Solve the subtraction problems, using the pictures to help if needed.

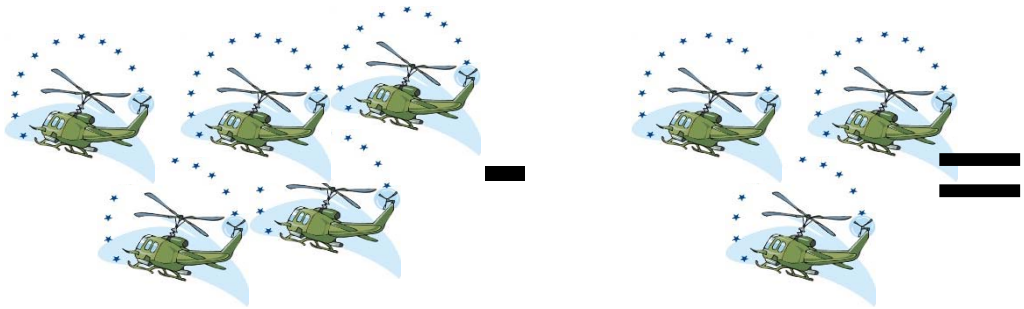

_____ - _____ = _____

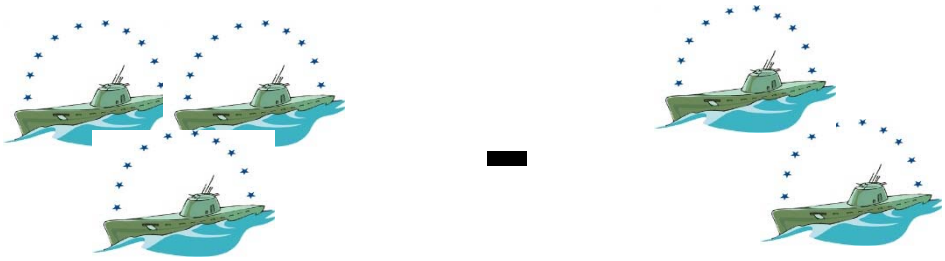

_____ - _____ = _____

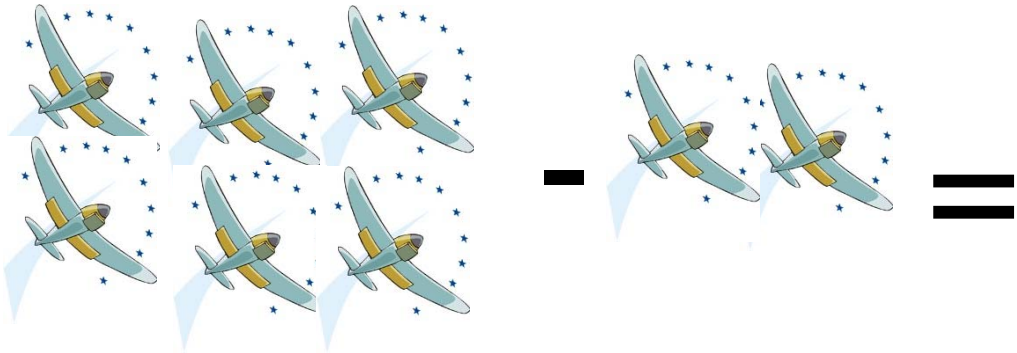

_____ - _____ = _____

Tons of Free Math Worksheets at: © www.MathWorksheetsLand.com

Name _____ Date _____

Answer Key

Instructions: Solve the subtraction problems, using the pictures to help if needed.

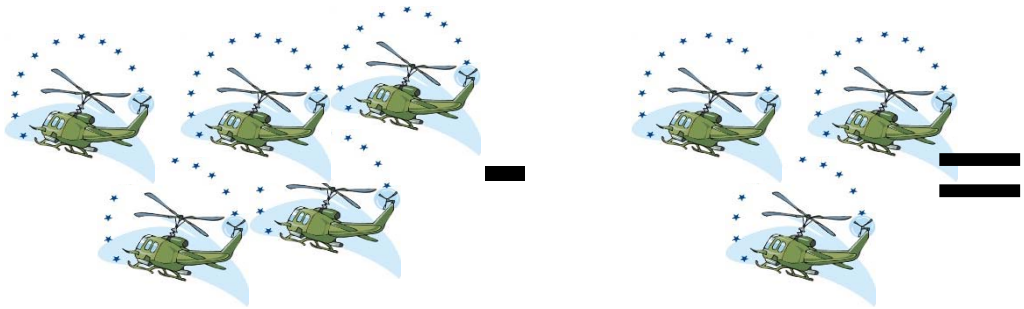

_____5_____ - ___3_____ = _____2___

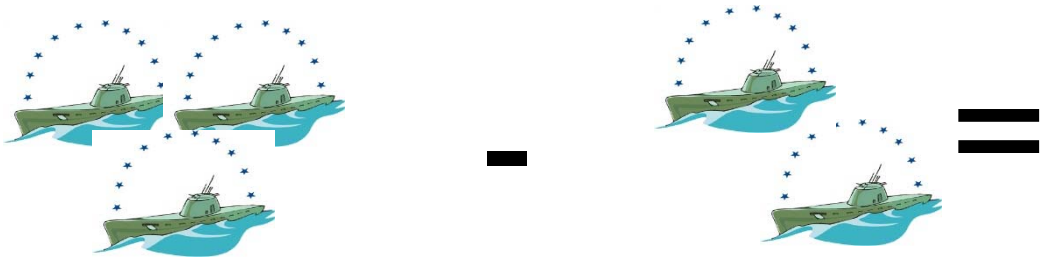

_____3_____ - _____2_____ = ____1____

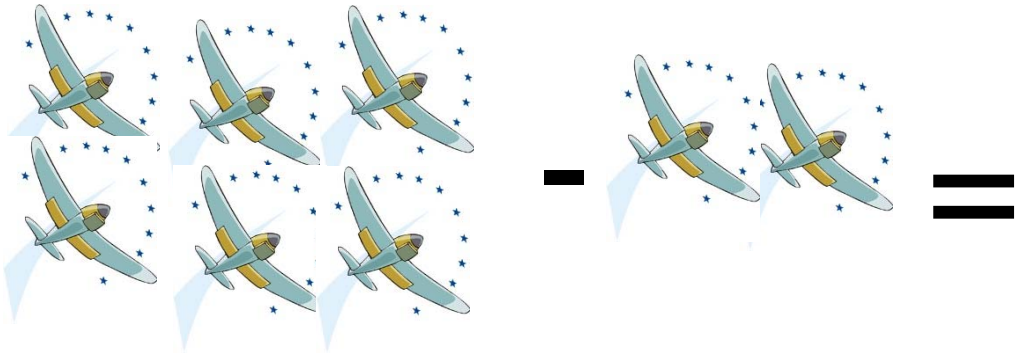

____6_____ - ___2_____ = ____4_____

Tons of Free Math Worksheets at: © www.MathWorksheetsLand.com