New Year's Determine the Biggest Discount

Name: _____ Date: _____

Directions: Determine which coupon gives you the best discount.

1. 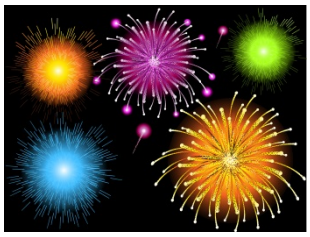 Boom Boom's Fireworks is having a huge sale. The original cost of a bundle of fireworks was $50. Which is the better coupon?

Take $15 off all Fireworks	20 % off any purchase
○	○

2. 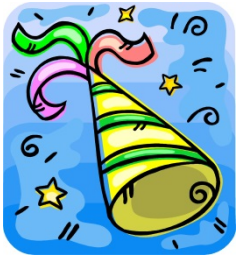 Mel's Party Supply Store is having a huge sale. The original cost of a pack of party hats was $8. Which is the better coupon?

40% off any purchase	Take $2 off all Party Hats
○	○

3. 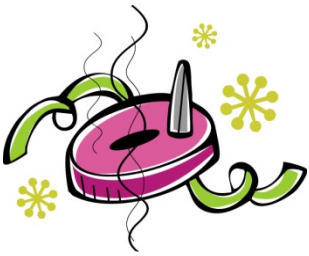 Nana's General Store is having a sale on all New Year's Eve Party supplies. The original price for a pack of noise makers was $12. Which is the better coupon?

Take $5 off all Noise Makers ○	60% off any purchase ○

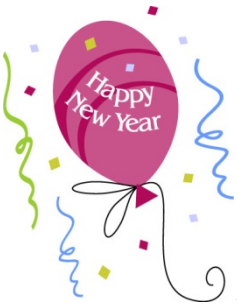

4. Super Balloon is having a sale on all balloons. The original price for a case of balloons was $22. What is the better coupon?

33% off any purchase	Take $10 off any case of balloons
○	○

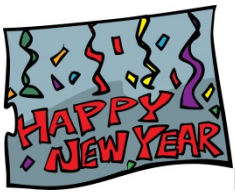

5. Party Party is having a sale on New Year's banners. The original price for a banner was $19. What is the better coupon?

54% off any purchase	Take $10 off all banners
○	○

New Year's Determine the Biggest Discount Answer Key

Directions: It's a big New Year's Day Sale. Determine which coupon gives you the best discount.

1. Boom Boom's Fireworks is having a huge sale. The original cost of a bundle of fireworks was $50. Which is the better coupon?

Take $15 off all Fireworks

2. Mel's Party Supply Store is having a huge sale. The original cost of a pack of party hats was $8. Which is the better coupon?

40% off any purchase

3. Nana's General Store is having a sale on all New Year's Eve Party supplies. The original price for a pack of noise makers was $12. Which is the better coupon?

60% off any purchase

4. Super Balloon is having a sale on all balloons. The original price for a case of balloons was $22. What is the better coupon?

Take $10 off any case of balloons

5. 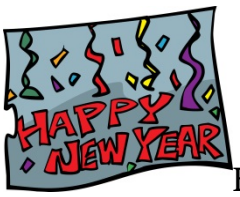

Party Party is having a sale on New Year's banners. The original price for a banner was $19. What is the better coupon?

54% off any purchase