Name _____ Date _____

Celebrating Hanukkah with Recording Data in Tally Charts, Picture Graphs, & Tables

Directions: Solve for the following charts, graphs, & tables.

1. Lizbeth's mom went shopping for Hanukkah supplies. She bought two Menorahs and five dreidels. Which of the following tables shows what Lizbeth's mom bought?

○

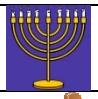	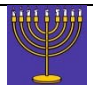			
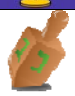	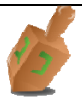	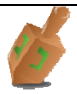	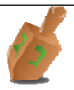	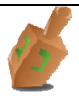

○

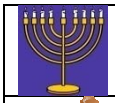	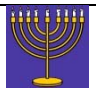	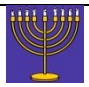	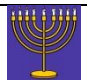	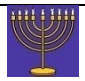		
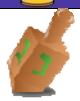	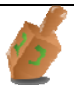					

2.

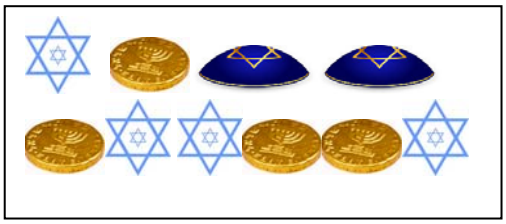

Which graph shows the correct number of Stars of David, Gelts, and Yakamas.

○

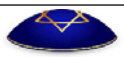	X		
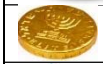	X	X	
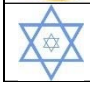	X	X	X

○

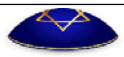	X	X		
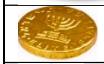	X	X	X	X
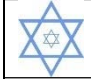	X	X	X	X

Name _____ Date _____

3. Which chart shows the correct number of doughnuts and presents?

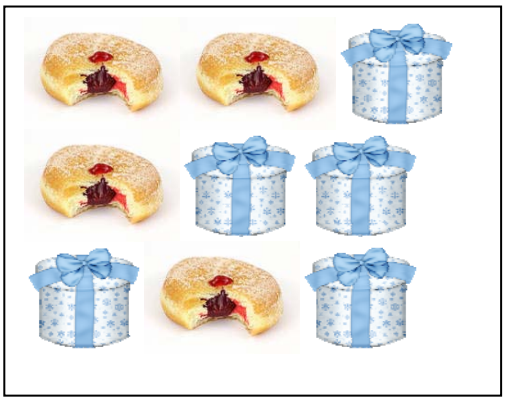

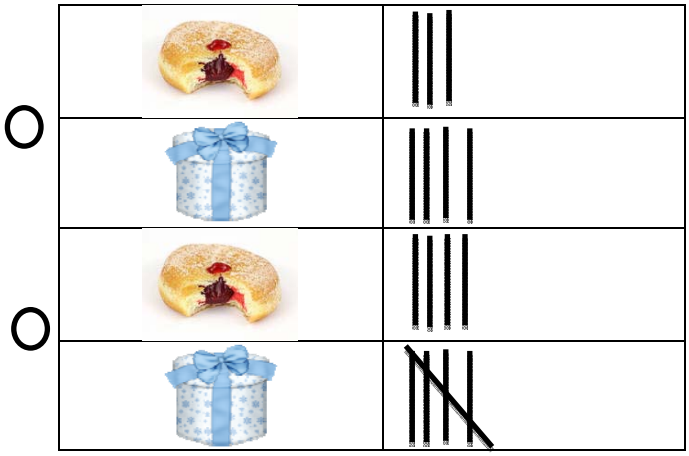

4. Which graph shows the correct number of presents and Star of Davids?

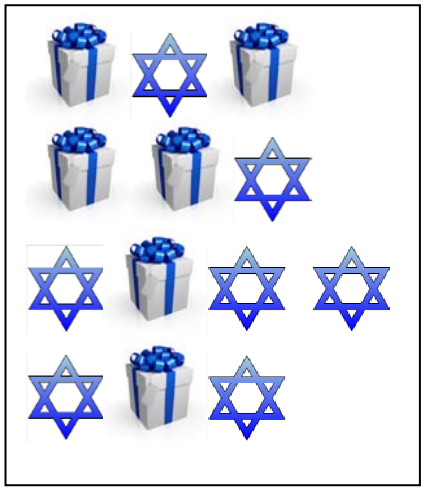

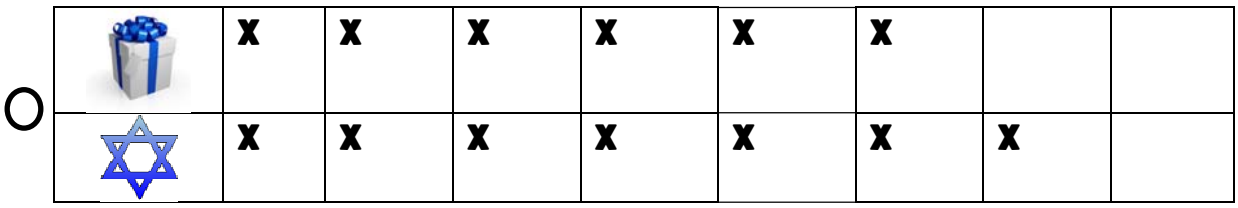

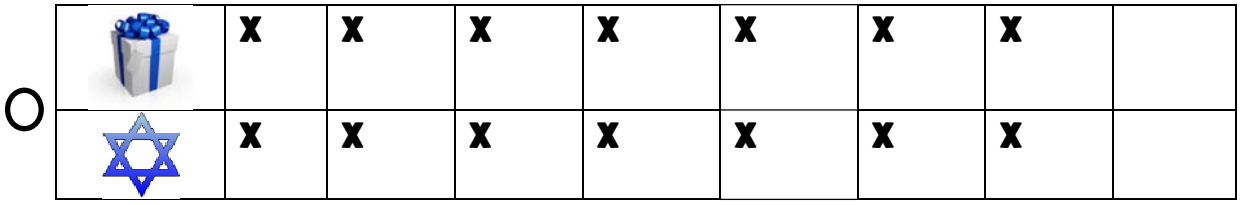

Name _____ Date _____

Celebrating Hanukkah with Recording Data in Tally Charts, Picture Graphs, & Tables Answer Key

Directions: Solve for the following charts, graphs, & tables.

1. Lizbeth's mom went shopping for Hanukkah supplies. She bought two Menorahs and five dreidels. Which of the following tables shows what Lizbeth's mom bought?

● 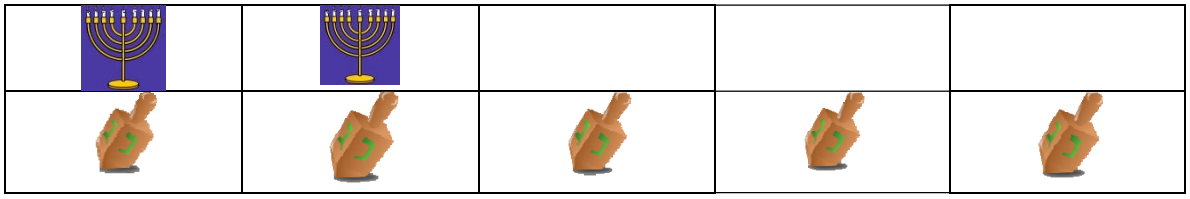

○ 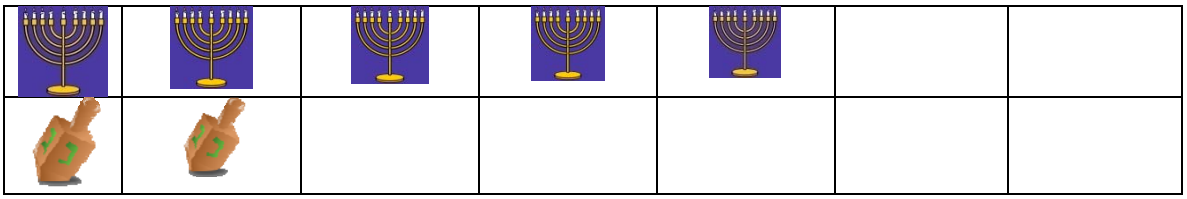

2.

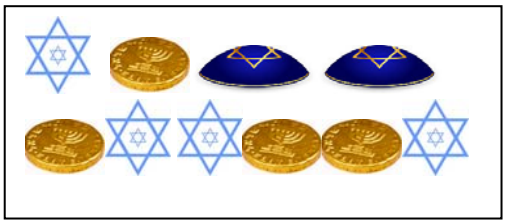

Which graph shows the correct number of Stars of David, Gelts, and Yakamas.

○ 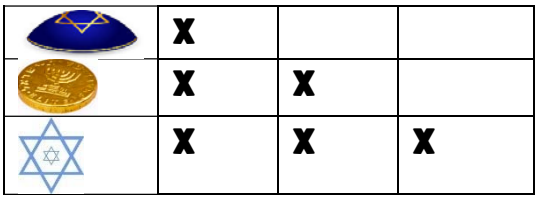

● 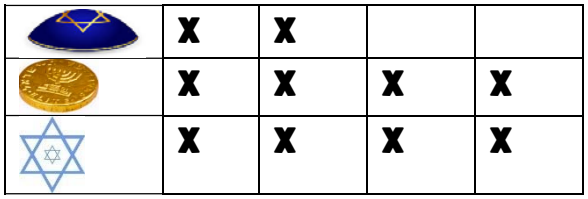

Name _____ Date _____

3. Which chart shows the correct number of doughnuts and presents?

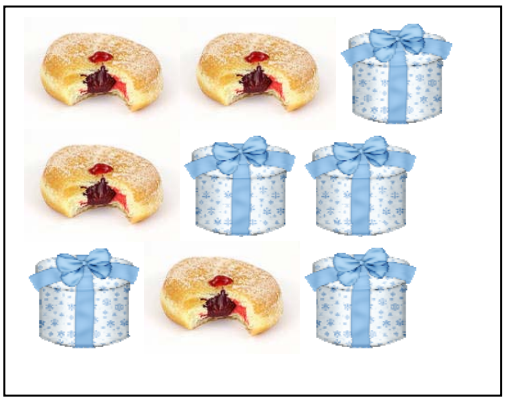

○

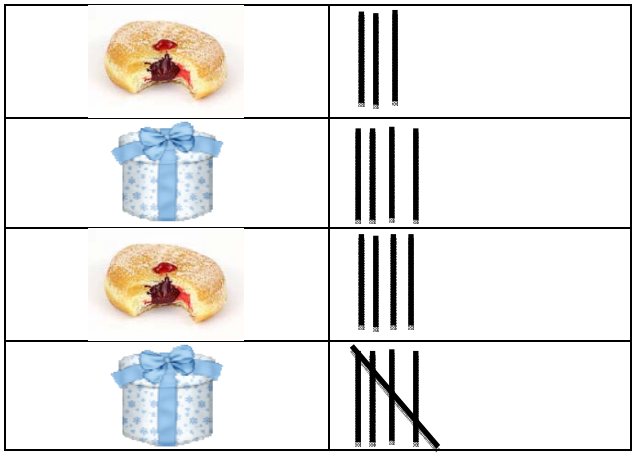

●

4.

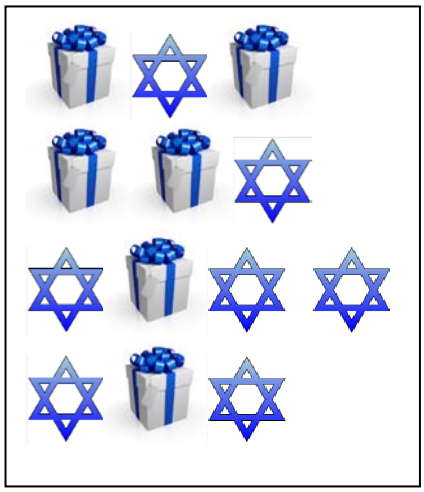

Which graph shows correct number presents and Stars of David?

●

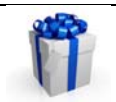	X	X	X	X	X	X		
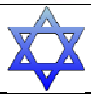	X	X	X	X	X	X	X	

○

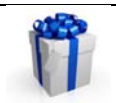	X	X	X	X	X	X	X	
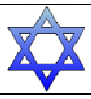	X	X	X	X	X	X	X	