Name: _____ Date: _____

The Monster Match

Directions: Use the pictures to answer the following addition and subtraction equations.

1.

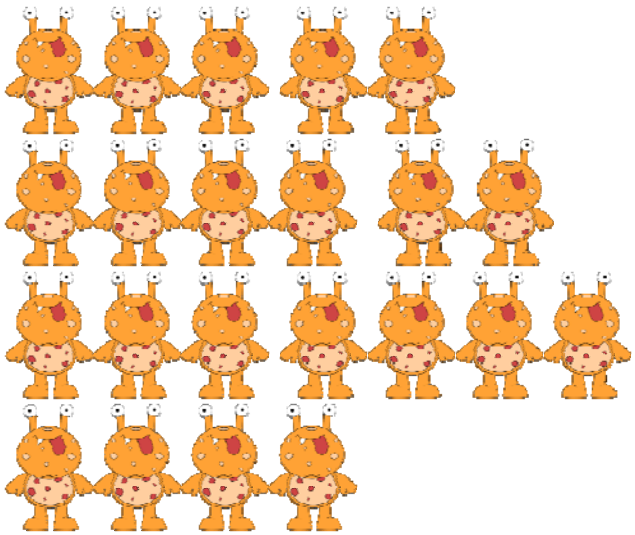

Which of the following sets of pictures shows the answer to 3 + 4?

2.

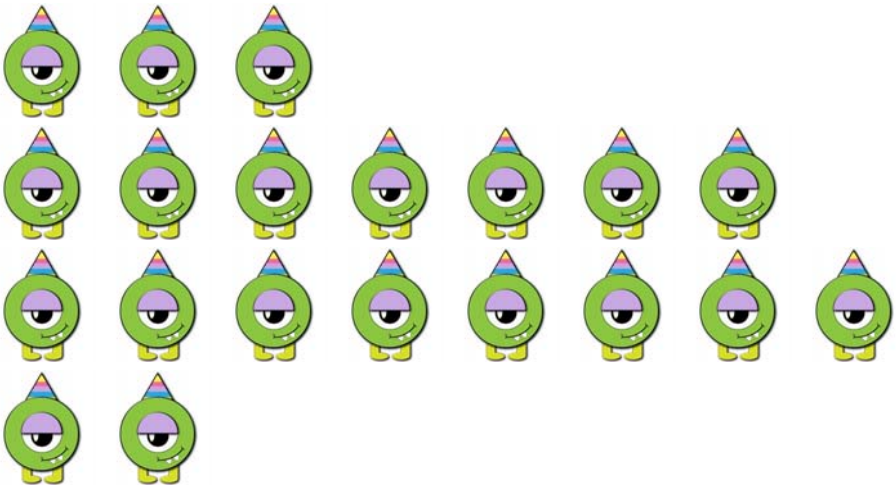

Which of the following sets of pictures shows the solution of 7 + 1?

3.

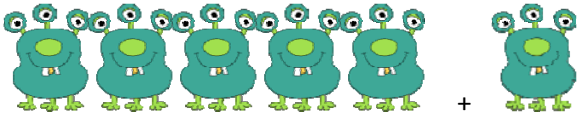

Find the answer to the following equation 5 + 1.

+ = _____

More Free Math Worksheets at: © www.mathworksheetsland.com

Name: _____ Date: _____

4.

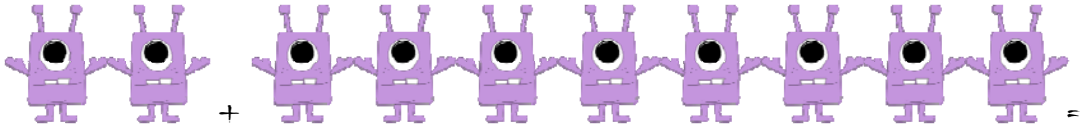

Find the answer to the following equation 2 + 8.

+ = _____

5.

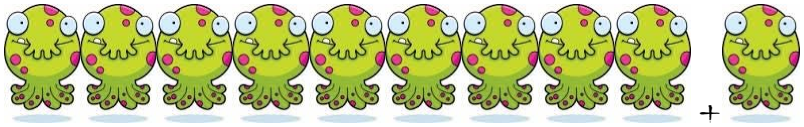

Find the answer to the following equation 9 + 1.

+ = _____

6. Find the answer to the following equation 6 + 4.

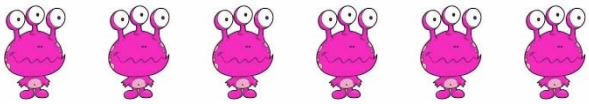

+

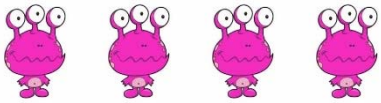

= _____

7.

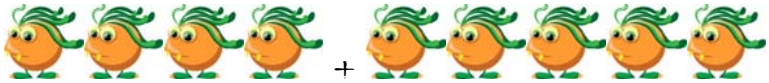

Find the answer to the following equation 4 + 5.

+ = _____

8. Find the answer to the following equation 3 + 5.

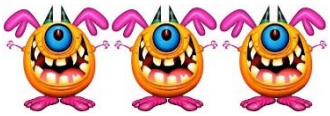

+

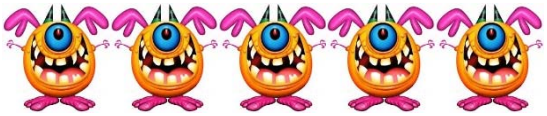

= _____

More Free Math Worksheets at: © www.mathworksheetsland.com

Name: _____ Date: _____

Answer Key

Directions: Use the pictures to answer the following addition and subtraction equations.

1. Which of the following sets of pictures shows the answer to 3 + 4?

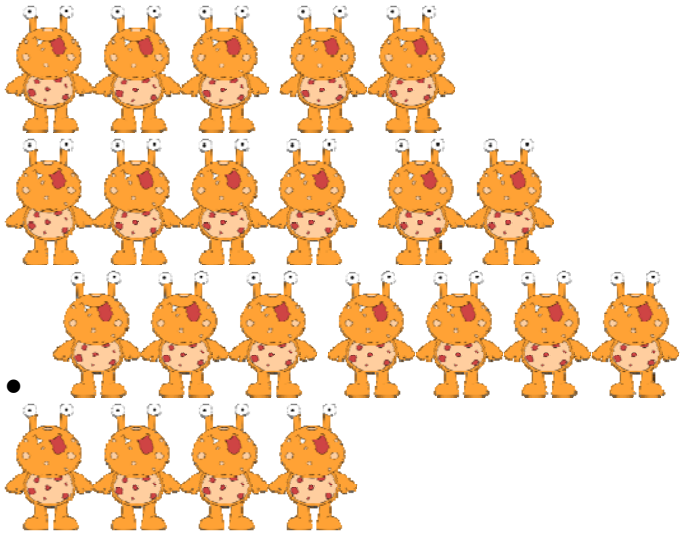

2. Which of the following sets of pictures shows the solution of 7 – 5?

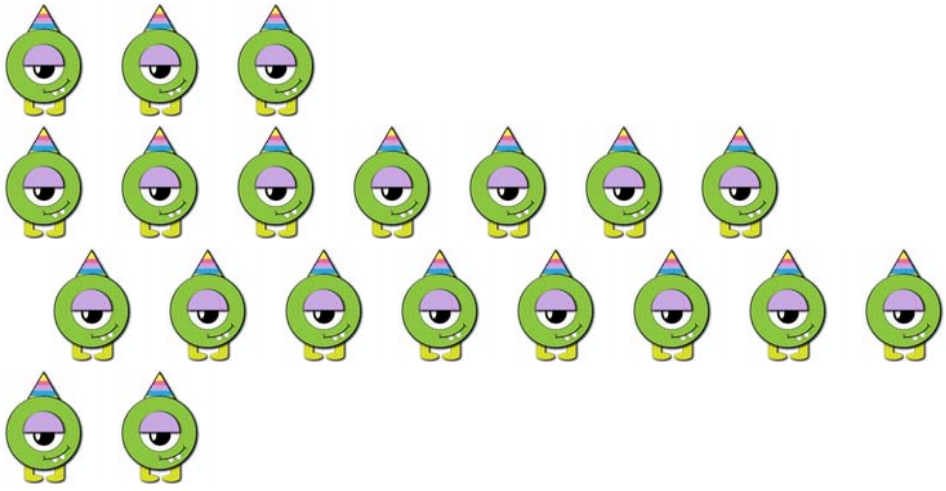

3. Find the answer to the following equation 5 +1.

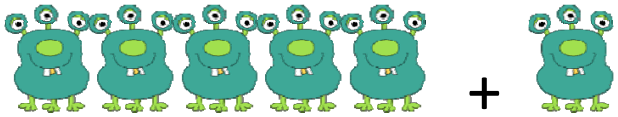 + = 6

Name: _____ Date: _____

4.

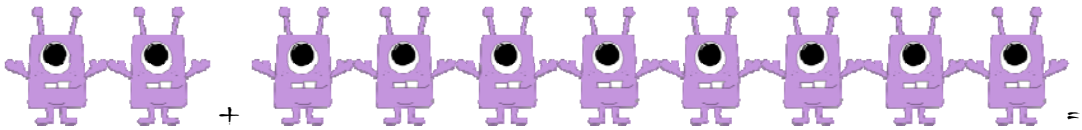

Find the answer to the following equation 2 + 8.

= 10

5.

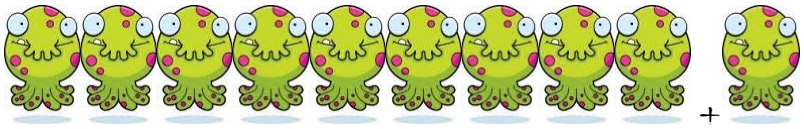

Find the answer to the following equation 9 + 1.

= 10

6. Find the answer to the following equation 6+ 4.

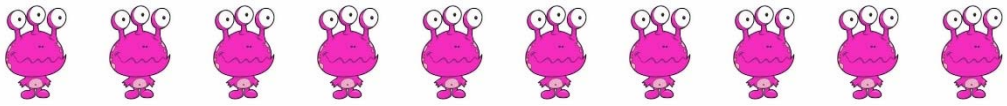

+

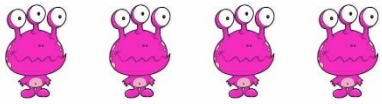

= 10

7.

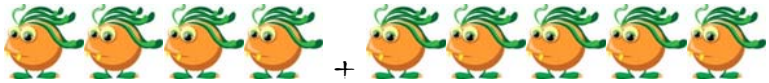

Find the answer to the following equation 4 + 5.

= 9

8. Find the answer to the following equation 3+ 5.

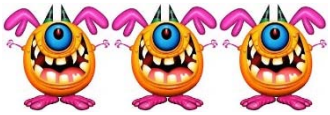

+

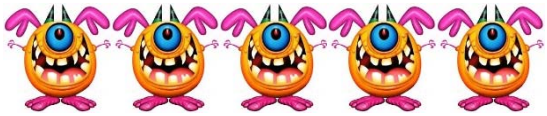

= 8

More Free Math Worksheets at: © www.mathworksheetsland.com