Name: _____ Date: _____

Halloween Interpreting Pictograph Worksheet

Directions: Use the Pictograph below to answer the following questions.

Number of candies each child received.

Lillian	
Deon	
Landon	
Jarvis	
Jasmine	

= 4 pieces of candy = 2 pieces of candy

1. Which child had 24 pieces of candy?
2. How many more pieces of candy did Landon receive than Jarvis?
3. How many pieces of candy did Deon receive?
4. Which child received the least amount of candy?
5. Which child received 14 pieces of candy?

More Free Math Worksheets at: © www.mathworksheetsland.com

Name: _____ Date: _____

Halloween Interpreting Pictograph Worksheet

Answer Key

Directions: Use the Pictograph below to answer the following questions.

Number of candies each child received.

Lillian	
Deon	
Landon	
Jarvis	
Jasmine	

= 4 pieces of candy = 2 pieces of candy

1. Which child had 24 pieces of candy? **Jasmine**
2. How many more pieces of candy did Landon receive than Jarvis? **8**
3. How many pieces of candy did Deon receive? **22**
4. Which child received the least amount of candy? **Jarvis**
5. Which child received 14 pieces of candy? **Lillian**

More Free Math Worksheets at: © www.mathworksheetsland.com